Find 2 ens

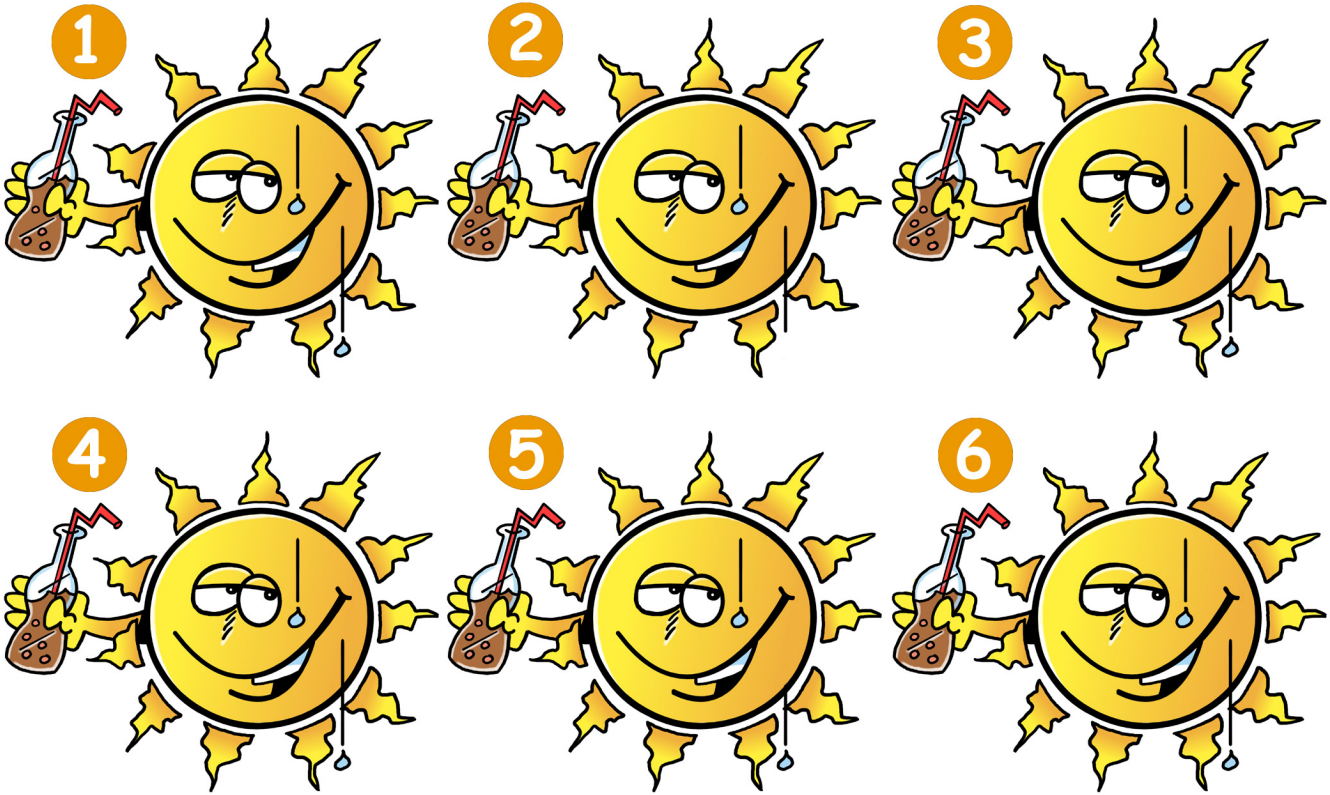

Kan du se hvilke to sole der er helt ens?

Copyright 2011 RB tegnestue

Løsning: Sol 3 og 4 er helt ens.